

VIDYA BHAWAN BALIKA VIDYAPEETH

CLASS-2

SUBJECT-MATHEMATICS

DATE- 07-01-2021





BY-KIRTI KUMARI

CHAPTER-10

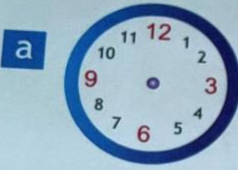
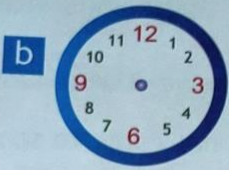


BASED ON NCERT PATTERN

PAGE NO.-170

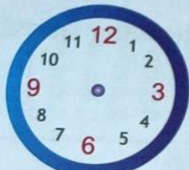

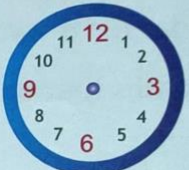

4. Write the time shown on the clock in two ways.

a  **b**  **c**  **d** 

5. Draw the two hands on the clocks to show the time.

a  **b**  **c**  **d** 

Half past 9 Quarter to 4 Quarter past 2 Half past 5

e  **f**  **g**  **h** 

6:45 3:15 12:30 2:10